Naam: _____

Meten 3B

Liniaal

Potlood

Eiland: Meten met meetinstrument
Doel: Meten van lengte van lijnen met een meetinstrument in centimeter

Opgave 1 Hoeveel centimeter is de lijn? _____ *cm*

_____

Opgave 2 Hoeveel centimeter is de lijn? _____ *cm*

_____

Opgave 3

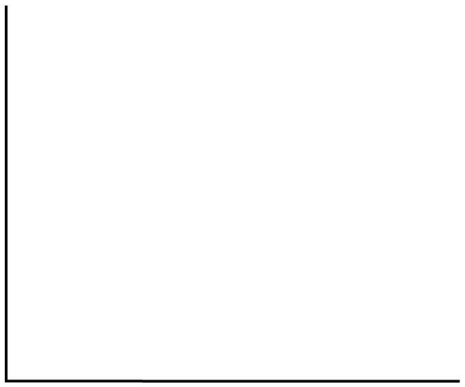

Hoeveel centimeter is de lijn?

_____ *cm*

Opgave 4

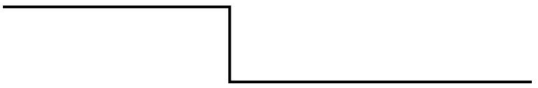

Hoeveel centimeter is de lijn?

_____ *cm*

Opgave 5

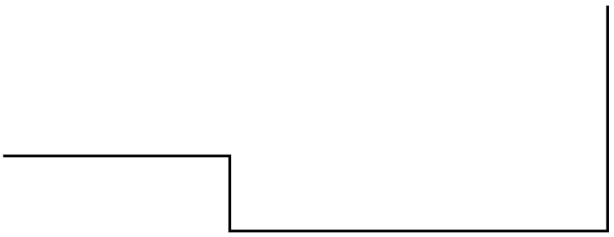

Hoeveel centimeter is de lijn? _____ *cm*

Opgave 6

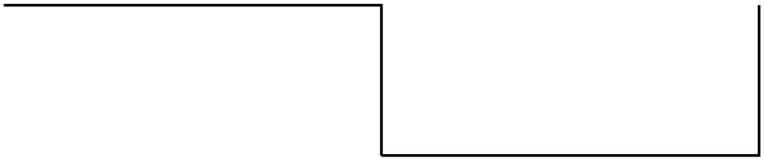

Hoeveel centimeter is de lijn? _____ *cm*

Naam: _____

Opgave 7

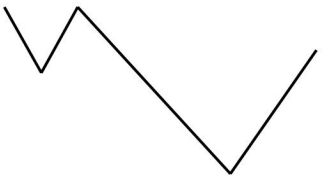

Hoeveel centimeter is de lijn? _____ *cm*

Opgave 8

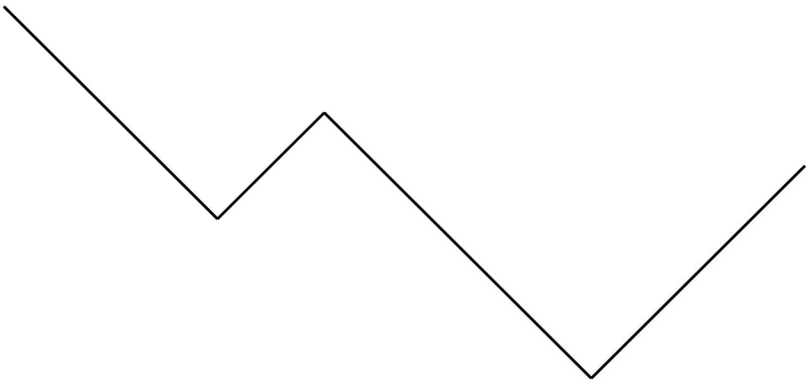

Hoeveel centimeter is de lijn? _____ *cm*

Opgave 9

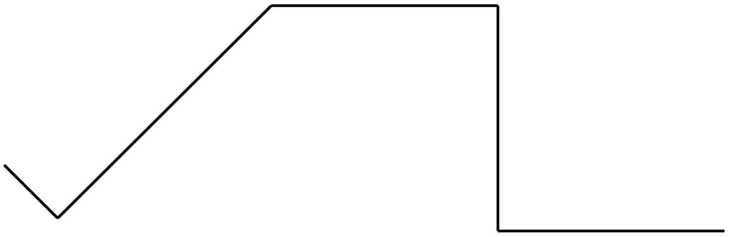

Hoeveel centimeter is de lijn? _____ *cm*

Opgave 10

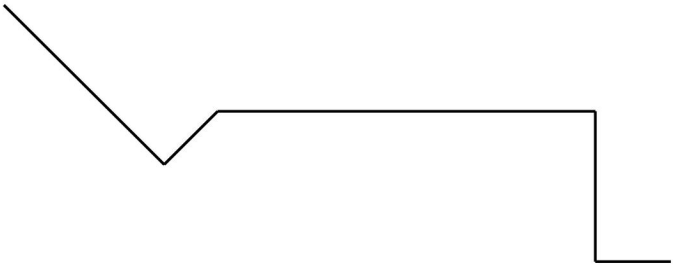

Hoeveel centimeter is de lijn? _____ *cm*