Naam: _____

Getalbegrip 5

Potlood

Eiland: Kennen van getallen
Doel: Schrijven van de getallen t/m 20

Opgave 1

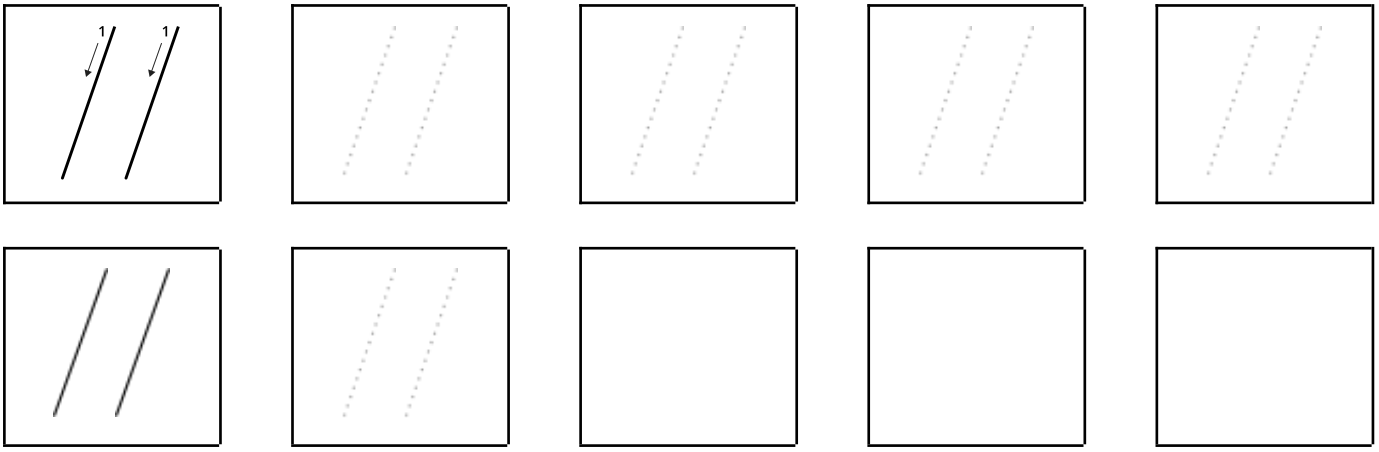

Schrijf het getal 11.

Opgave 2

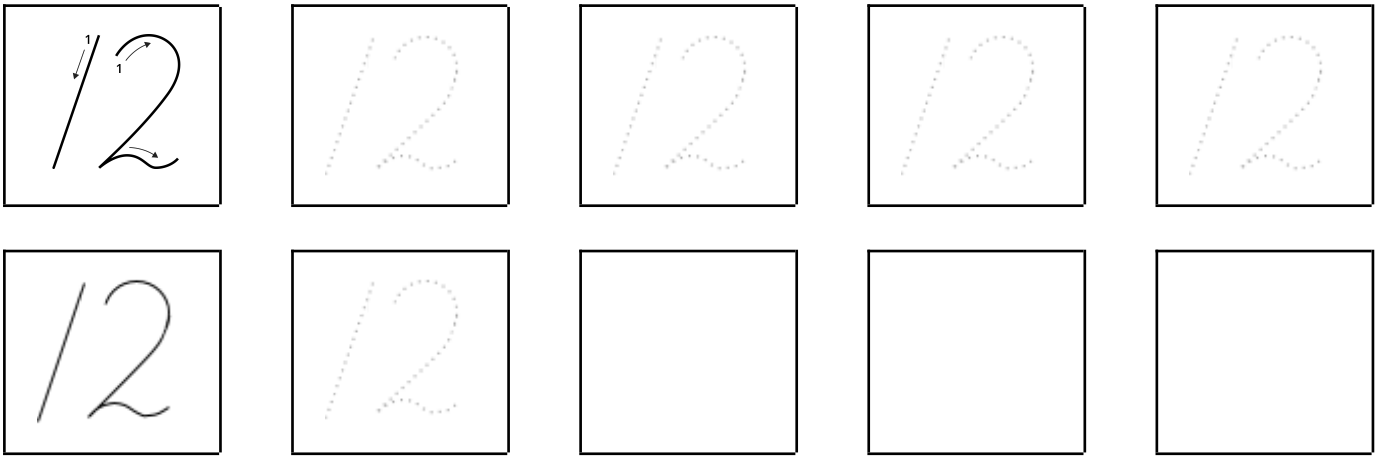

Schrijf het getal 12.

Naam: _____

Opgave 3

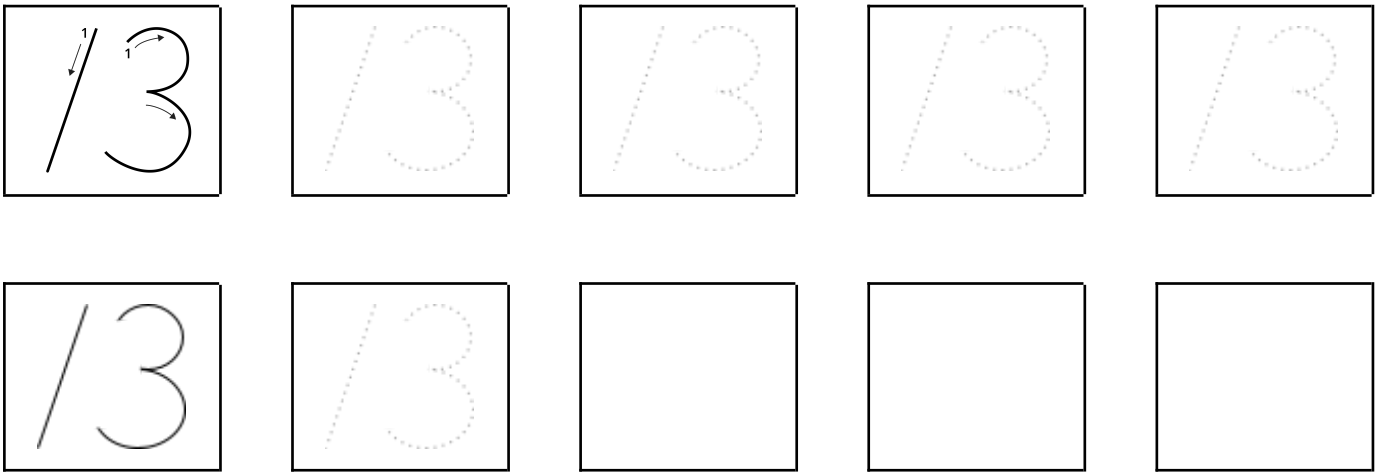

Schrijf het getal 13.

Opgave 4

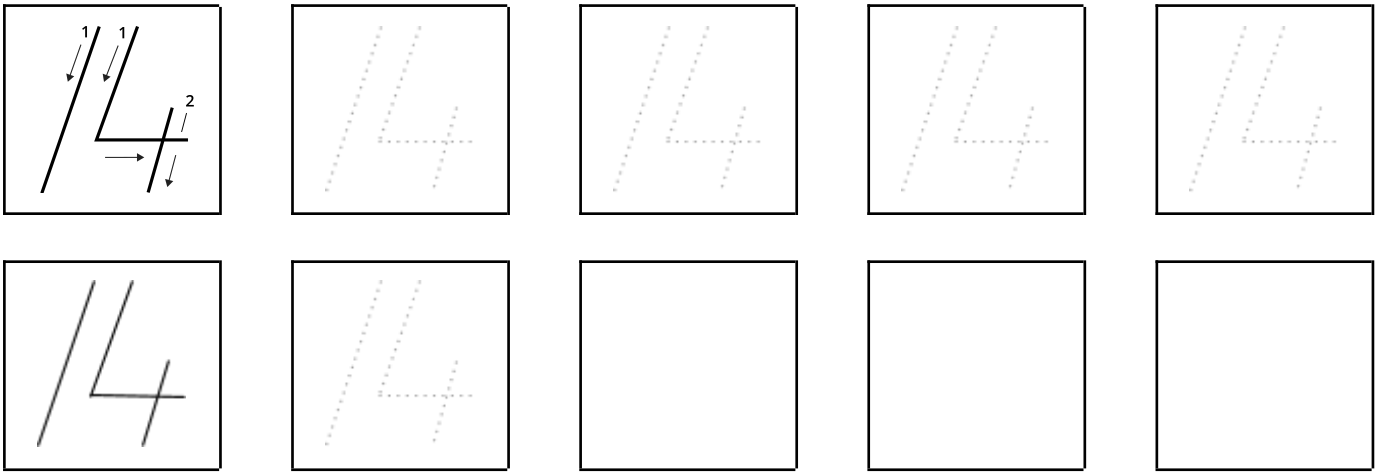

Schrijf het getal 14.

Opgave 5

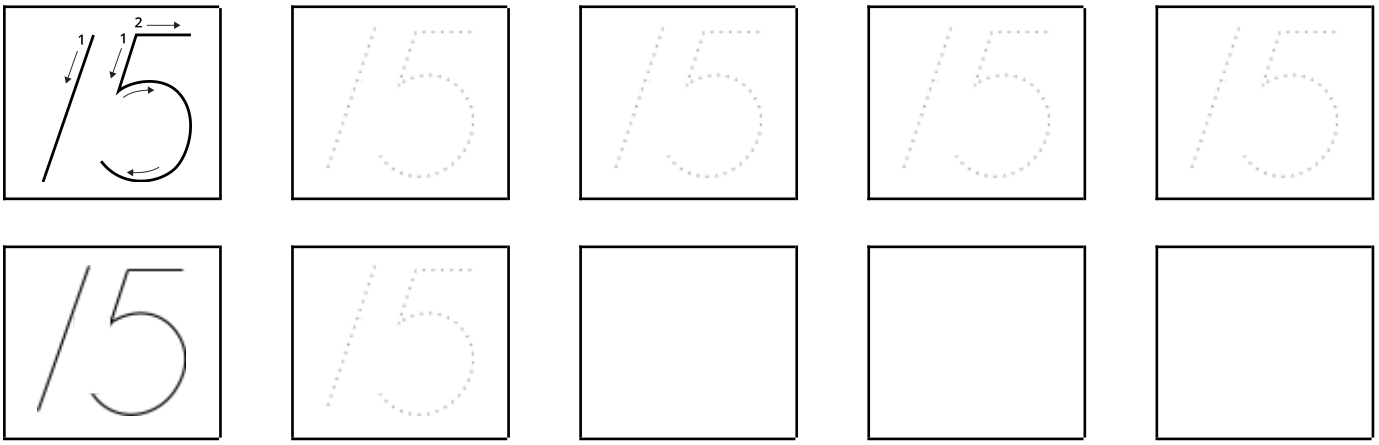

Schrijf het getal 15.

Naam: _____

Opgave 6

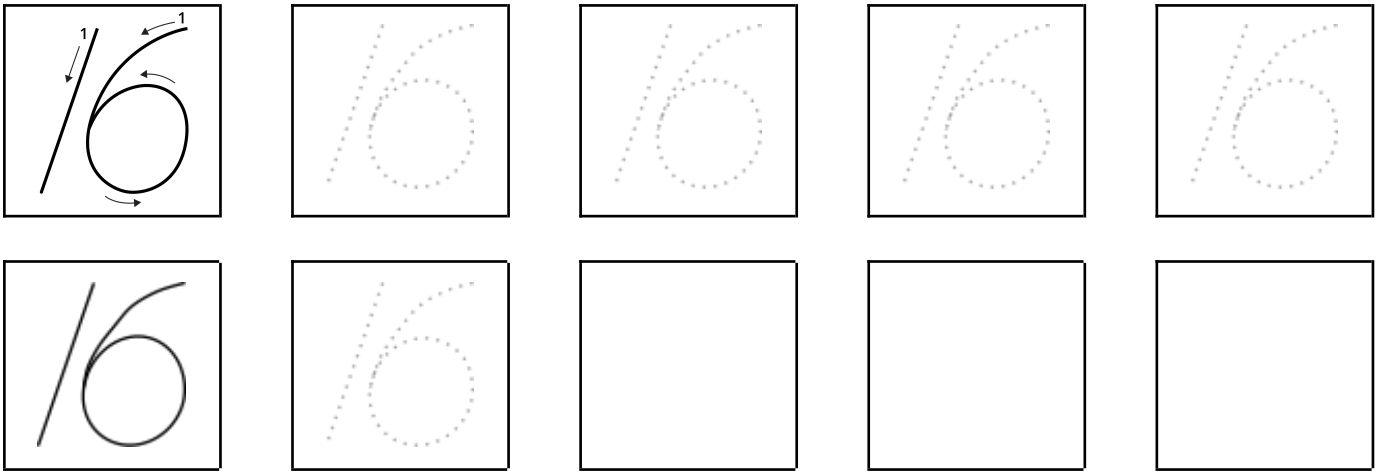

Schrijf het getal 16.

Opgave 7

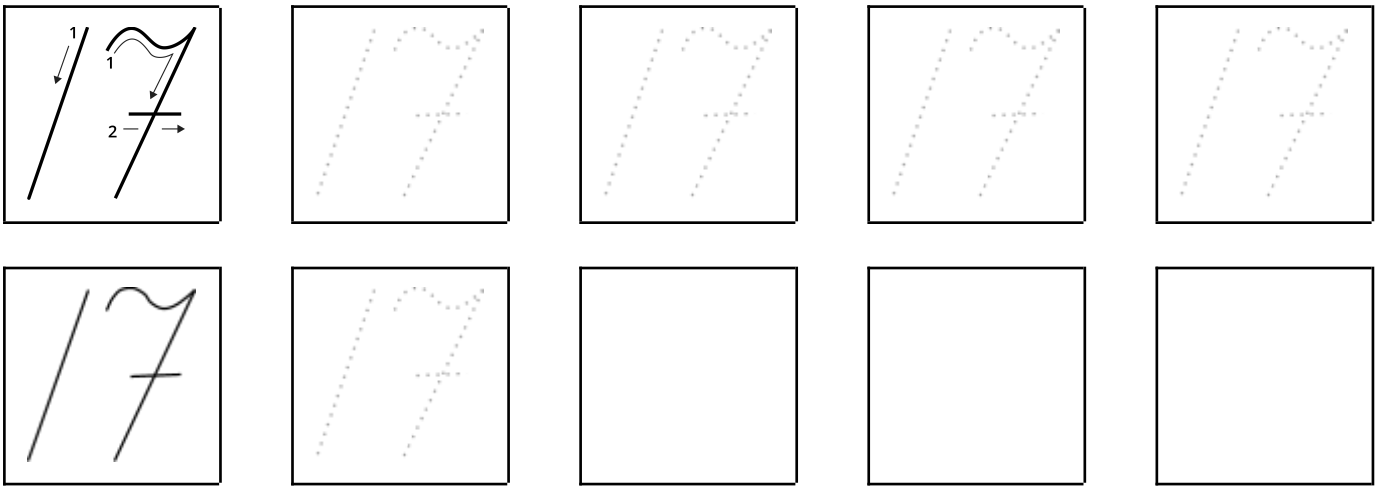

Schrijf het getal 17.

Opgave 8

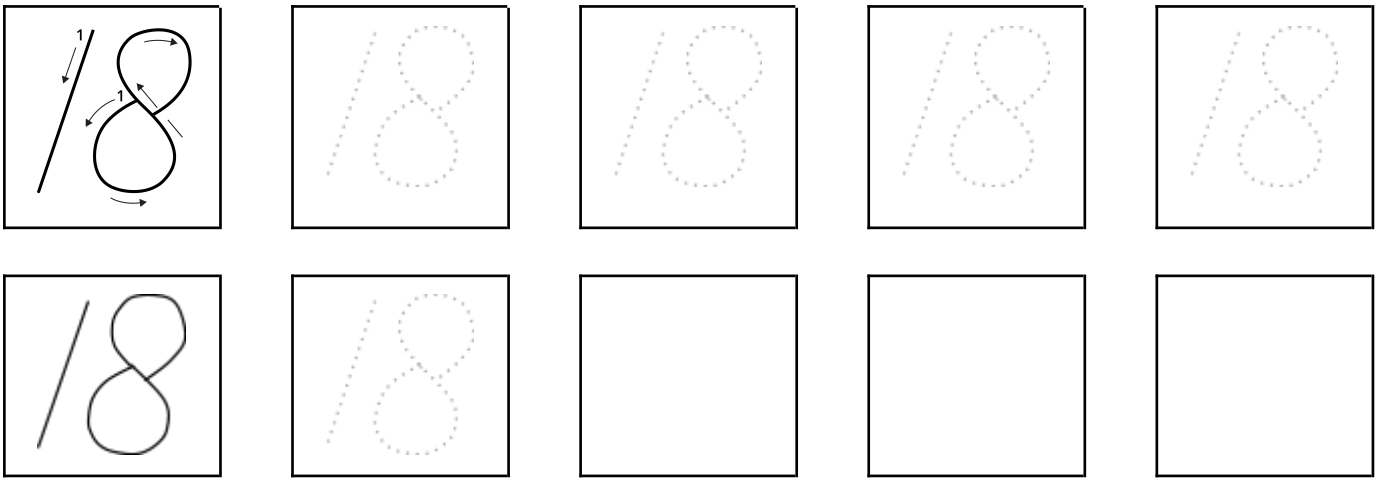

Schrijf het getal 18.

Naam: _____

Opgave 9

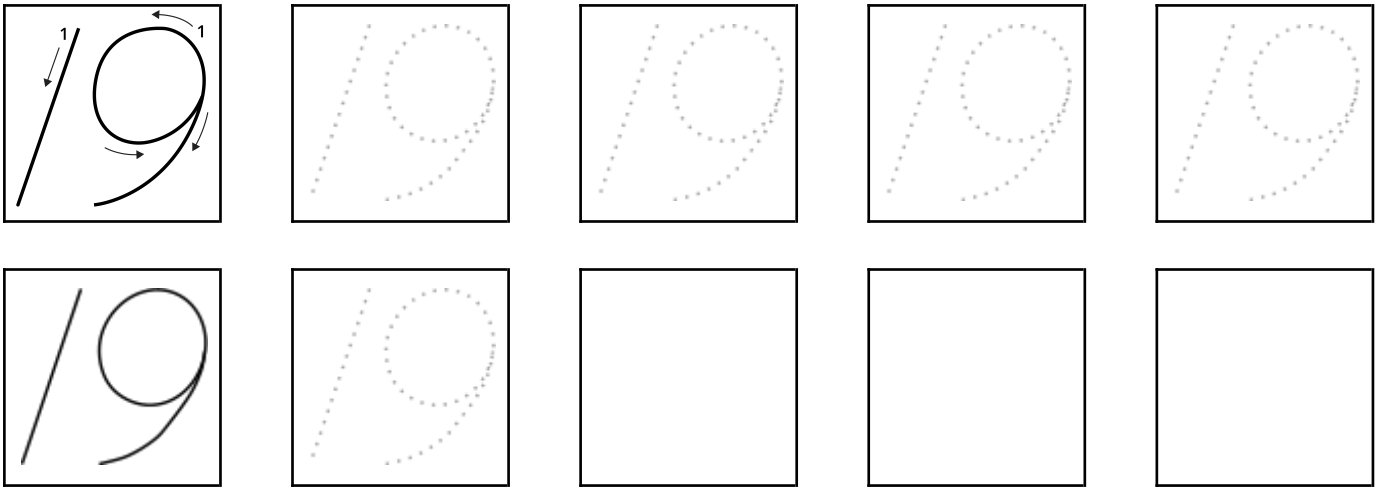

Schrijf het getal 19.

Opgave 10

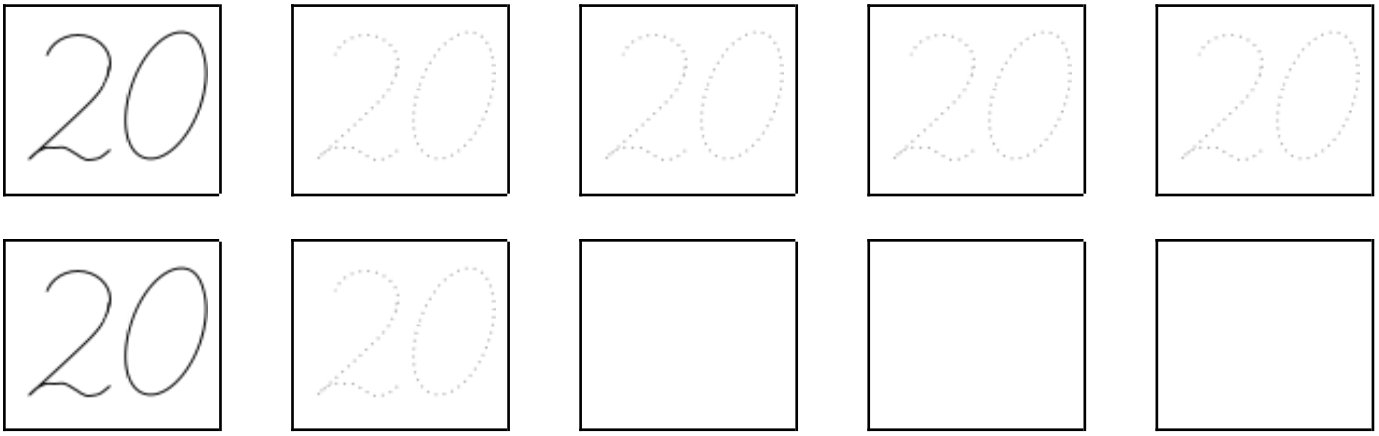

Schrijf het getal 20.